مسابقة في الفيزياء
المدة : ساعتان

الاسم:
الرقم:

This exam is formed of three obligatory exercises in three pages numbered from 1 to 3. The use of non-programmable calculators is allowed.

First Exercise (7 points) Collision and the laws of conservation

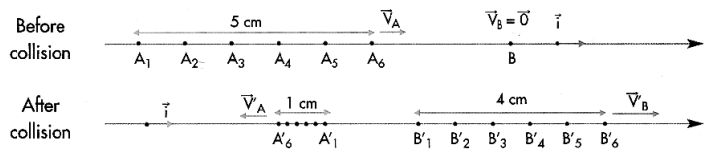

In order to study the collision between two bodies, we use a horizontal air table that is equipped with a launcher and two pucks (A) and (B) of respective masses $m_A = 0.2$ kg and $m_B = 0.3$ kg.

(A), thrown with the velocity $\vec{V}_A = V_A\,\vec{i}$, enters in a head-on collision with (B), initially at rest. (A) rebounds with the velocity $\vec{V}'_A = V'_A\,\vec{i}$, and (B) is projected with the velocity $\vec{V}'_B = V'_B\,\vec{i}$.

The figure below shows, in real dimensions, a part of the dot-prints, that register the positions of the centers of masses of (A) and (B), obtained when the time interval separating two successive dots is $\tau = 20$ ms.

A) Law related to the linear momentum

I) 1) Show, using the above dot-prints, that the velocities V_A, V'_A and V'_B are constant and calculate the algebraic values $\vec{V}_A$, $\vec{V}'_A$ and $\vec{V}'_B$.

2) Determine the linear momentums $\vec{P}_A$ and $\vec{P}'_A$ of the puck (A), before and after collision respectively and that $\vec{P}'_B$ of the puck (B) after collision.

3) Deduce the linear momentums, $\vec{P}$ and $\vec{P}'$, of the center of mass of the system [(A) and (B)] before and after collision respectively.

4) Compare $\vec{P}$ and $\vec{P}'$ then conclude.

II) 1) Name the forces acting on the system [(A), (B)].

2) What is the value of the resultant of these forces?

3) This result agrees with the conclusion of (I - 4). Why?

B) **Law related to the kinetic energy**

1) Calculate the kinetic energy of the system [(A), (B)] before and after collision.

2) Deduce the nature of this collision.

<u>Second Exercise</u> (7 points) The transformer

The purpose of this exercise is to study the principle of functioning of an ideal transformer and its role.

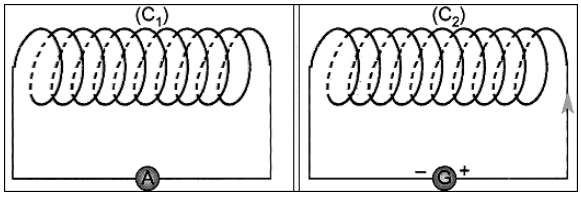

Consider two coils, (C_1) of 1000 turns and (C_2) of 500 turns; the surface area of each of the turns of (C_1) and (C_2) is 100 cm^2.

A) Principle of functioning

The coil (C_1) is connected to a sensitive ammeter (A) and the coil (C_2) is connected across a generator thus forming two closed circuits. (Fig. 1)

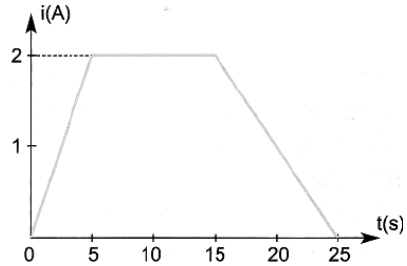

The coil (C_2) carries then a current i that varies with time as shown in the graph of figure 2. As a resultat, (C_2) produces, through (C_1), a magnetic field $\vec{B}$ supposed uniform of magnitude $B = 2x10^{-3}\,i$ (B in T and i in A).

1) Give the expression of the magnetic flux crossing (C_1) in terms of i.
2) Give the expression of e, the e.m.f. induced in (C_1).
3) Find the values of e for $0s \leq t \leq 25\,s$.
4) Trace the graph giving the variation of e as a function of time t for $0s \leq t \leq 25\,s$.
   Scale: on the time axis: 1cm → 5 s and on the axis of e: 1cm → 4 mV.
5) Draw again figure 1 and indicate, using Lenz's law, the direction of the current induced in (C_1), i the interval of time $0s \leq t \leq 5\,s$.

B) Role

The coils (C_1) and (C_2), disconnected from the preceding circuit, are used to construct an ideal transformer (T) using a convenient iron core. (C_1) and (C_2) are respectively the primary and the secondary.

1) We connect across (C_1) a sinusoidal alternating voltage of effective value $V_1 = 220$ V. A voltmeter, in AC mode connected across (C_2), reads a value V_2.
   a) Give a simplified diagram of (T).
   b) Does (T) act as a step-up or a step-down transformer? Justify your answer and calculate V_2.

2) A lamp, connected across the terminals of (C_2), carries a current of effective value $I_2 = 1$ A. Calculate the effective current I_1 carried by the coil (C_1).

<u>Third exercise</u> (6 points) Nuclear fission

Given: mass of a neutron: $m_n = 1.00866$ u

mass of a 235 uranium nucleus : $m(^{235}U) = 234.99342$ u

mass an iodine nucleus A: $m(^{A}I) = 138.89700$ u

mass of a 94 yttrium nucleus 94: $m(^{94}Y) = 93.89014$ u

$1\ u = 1.66054 \times 10^{27}$ kg $= 931.5$ MeV/c^2.

1 eV$= 1.6 \times 10^{-19}$ J

In a nuclear power station, the fissionable fuel is made up of 235 uranium nuclei. The nuclei that undergo a nuclear reaction must have been bombarded with a thermal neutron.

1) One of the possible reactions that the uranium 235 undergoes has the form of:

$${}^{1}_{0}n + {}^{235}_{92}U \rightarrow {}^{A}_{53}I + {}^{92}_{Z}Y + 3{}^{1}_{0}n + \gamma .$$

a) The 235 uranium nucleus is fissionable. Why?

b) The nuclear reaction that the 235 uranium nucleus undergoes is said to be provoked. A provoked reaction is one of two types of nuclear reactions. Name the other type and tell how it can be distinguished from the other.

c) Determine the values of A and Z specifying the supporting laws.

d) Calculate the energy liberated during the preceding reaction.

In what form does this liberated energy appear?

2) The nuclear power station converts 30% of the liberated energy into electrical energy.

Calculate the mass of 235 uranium consumed by the power station during one day if the electric power it supplies is 6×10^{8} W.